UNIVERSITY OF CAMBRIDGE INTERNATIONAL EXAMINATIONS
General Certificate of Education Advanced Subsidiary Level and Advanced Level

| CANDIDATE NAME | |
|---|---|

| CENTRE NUMBER | | | | | | CANDIDATE NUMBER | | | | |
|---|---|---|---|---|---|---|---|---|---|---|

*1499884392*

**CHEMISTRY** **9701/21**

Paper 2 Structured Questions AS Core **October/November 2011**

**1 hour 15 minutes**

Candidates answer on the Question Paper.

Additional Materials: Data Booklet

**READ THESE INSTRUCTIONS FIRST**

Write your name, Centre number and candidate number on all the work you hand in.
Write in dark blue or black pen.
You may use a pencil for any diagrams, graphs, or rough working.
Do not use staples, paper clips, highlighters, glue or correction fluid.
DO **NOT** WRITE ON ANY BARCODES.

Answer **all** questions.
You may lose marks if you do not show your working or if you do not use appropriate units.
A Data Booklet is provided.

The number of marks is given in brackets [ ] at the end of each question or part question.
At the end of the examination, fasten all your work securely together.

| For Examiner's Use | |
|---|---|
| 1 | |
| 2 | |
| 3 | |
| 4 | |
| 5 | |
| Total | |

This document consists of **11** printed pages and **1** blank page.

DC (CB (BN)) 32710/4
© UCLES 2011

UNIVERSITY of CAMBRIDGE International Examinations

**[Turn over**

https://xtremepape.rs/

Answer **all** the questions in the space provided.

*For Examiner's Use*

**1** Compound **A** is an organic compound which contains carbon, hydrogen and oxygen.

When 0.240 g of the vapour of **A** is slowly passed over a large quantity of heated copper(II) oxide, CuO, the organic compound **A** is completely oxidised to carbon dioxide and water. Copper is the only other product of the reaction.

The products are collected and it is found that 0.352 g of $CO_2$ and 0.144 g of $H_2O$ are formed.

**(a) In this section, give your answers to <u>three</u> decimal places.**

**(i)** Calculate the mass of carbon present in 0.352 g of $CO_2$.

Use this value to calculate the amount, in moles, of carbon atoms present in 0.240 g of **A**.

**(ii)** Calculate the mass of hydrogen present in 0.144 g of $H_2O$.

Use this value to calculate the amount, in moles, of hydrogen atoms present in 0.240 g of **A**.

**(iii)** Use your answers to calculate the mass of oxygen present in 0.240 g of **A**.

Use this value to calculate the amount, in moles, of oxygen atoms present in 0.240 g of **A**.

[6]

© UCLES 2011



https://xtremepape.rs/

For Examiner's Use

**(b)** Use your answers to **(a)** to calculate the empirical formula of **A**.

[1]

**(c)** When a 0.148 g sample of **A** was vapourised at 60°C, the vapour occupied a volume of 67.7 $cm^3$ at a pressure of 101 kPa.

**(i)** Use the general gas equation $pV = nRT$ to calculate $M_r$ of **A**.

$M_r$ =.....

**(ii)** Hence calculate the molecular formula of **A**.

[3]

**(d)** Compound **A** is a liquid which does **not** react with 2,4-dinitrophenylhydrazine reagent or with aqueous bromine.

Suggest **two** structural formulae for **A**.

| | |
|---|---|
| | |

[2]

**(e)** Compound **A** contains only carbon, hydrogen and oxygen.

Explain how the information on the opposite page about the reaction of **A** with CuO confirms this statement.

.....

..... [1]

[Total: 13]



https://xtremepape.rs/

For Examiner's Use

**2**

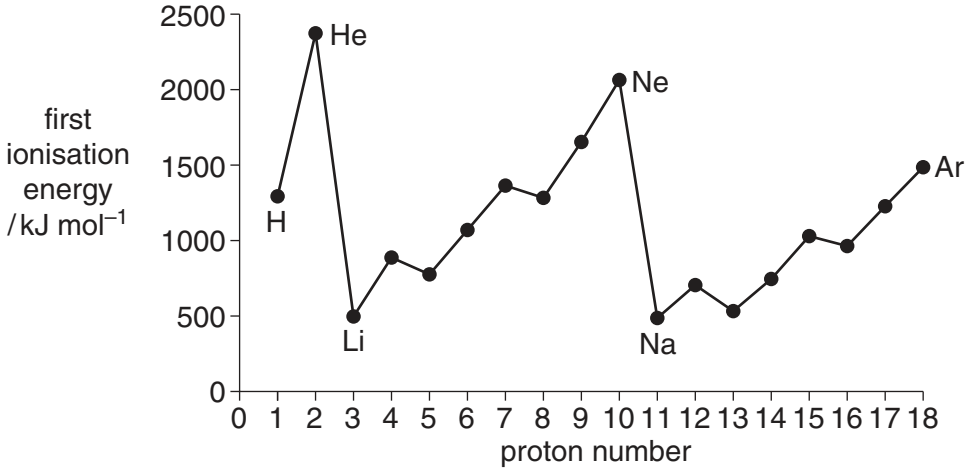

The Periodic Table we currently use is derived directly from that proposed in 1869 by Mendeleev who had noticed patterns in the physical and chemical properties of the elements he had studied.

The diagram below shows the first ionisation energies of the first 18 elements of the Periodic Table.

**(a)** Give the equation, including state symbols, for the first ionisation energy of sulfur.

..... [2]

**(b)** Explain why there is a **general** increase in first ionisation energies across the Period from sodium to argon.

.....

.....

.....

..... [3]

**(c)** **(i)** Explain why the first ionisation energy of magnesium is greater than that of aluminium.

.....

.....

.....

**(ii)** Explain why the first ionisation energy of phosphorus is greater than that of sulfur.

.....

.....

..... [4]



https://xtremepape.rs/

For Examiner's Use

The table below refers to the elements of the third Period sodium to sulfur and is incomplete.

| element | Na | Mg | A*l* | Si | P | S |
|---|---|---|---|---|---|---|
| conductivity | | | high | | | |
| melting point | | | high | | | |

**(d)** **(i)** Complete the 'conductivity' row by using **only** the words 'high', 'moderate' or 'low'.

**(ii)** Complete the 'melting point' row by using **only** the words 'high' or 'low'. [5]

When Mendeleev published his first Periodic Table, he left gaps for elements that had yet to be discovered. He also predicted some of the physical and chemical properties of these undiscovered elements.

For one element, **E**, he correctly predicted the following properties.

| | |
|---|---|
| melting point of the element | high |
| melting point of the oxide | high |
| boiling point of the chloride | low |

The element **E** was in the fourth Period and was one of the elements from gallium, proton number 31, to bromine, proton number 35.

**(e)** By considering the properties of the third Period elements aluminium to chlorine, suggest the identity of the fourth Period element **E**.

..... [1]

[Total: 15]



https://xtremepape.rs/

For Examiner's Use

**3** For some chemical reactions, such as the thermal decomposition of potassium hydrogencarbonate, $KHCO_3$, the enthalpy change of reaction cannot be measured directly.

In such cases, the use of Hess' Law enables the enthalpy change of reaction to be calculated from the enthalpy changes of other reactions.

**(a)** State Hess' Law.

.....

.....

..... [2]

In order to determine the enthalpy change for the thermal decomposition of potassium hydrogencarbonate, two separate experiments were carried out.

**experiment 1**

30.0 $cm^3$ of 2.00 mol $dm^{-3}$ hydrochloric acid (an excess) was placed in a conical flask and the temperature recorded as 21.0 °C.
When 0.0200 mol of potassium carbonate, $K_2CO_3$, was added to the acid and the mixture stirred with a thermometer, the maximum temperature recorded was 26.2 °C.

**(b) (i)** Construct a balanced equation for this reaction.

.....

**(ii)** Calculate the quantity of heat produced in **experiment 1**, stating your units.
Use relevant data from the *Data Booklet* and assume that all solutions have the same specific heat capacity as water.

**(iii)** Use your answer to **(ii)** to calculate the enthalpy change per mole of $K_2CO_3$.
Give your answer in kJ $mol^{-1}$ and include a sign in your answer.

**(iv)** Explain why the hydrochloric acid must be in an excess.

.....

..... [4]



https://xtremepape.rs/

**experiment 2**

*For Examiner's Use*

The experiment was repeated with 0.0200 mol of potassium hydrogencarbonate, $KHCO_3$.
All other conditions were the same.
In the second experiment, the temperature fell from 21.0 °C to 17.3 °C.

**(c)** **(i)** Construct a balanced equation for this reaction.

.....

**(ii)** Calculate the quantity of heat absorbed in **experiment 2**.

**(iii)** Use your answer to **(ii)** to calculate the enthalpy change per mole of $KHCO_3$.
Give your answer in kJ $mol^{-1}$ and include a sign in your answer.

[3]

**(d)** When $KHCO_3$ is heated, it decomposes into $K_2CO_3$, $CO_2$ and $H_2O$.

$$2KHCO_3 \longrightarrow K_2CO_3 + CO_2 + H_2O$$

Use Hess' Law and your answers to **(b)(iii)** and **(c)(iii)** to calculate the enthalpy change for this reaction.
Give your answer in kJ $mol^{-1}$ and include a sign in your answer.

[2]

[Total: 11]



https://xtremepape.rs/

For Examiner's Use

**4** But-1-ene, $CH_3CH_2CH{=}CH_2$, is an important compound in the petrochemical industry.

**(a)**

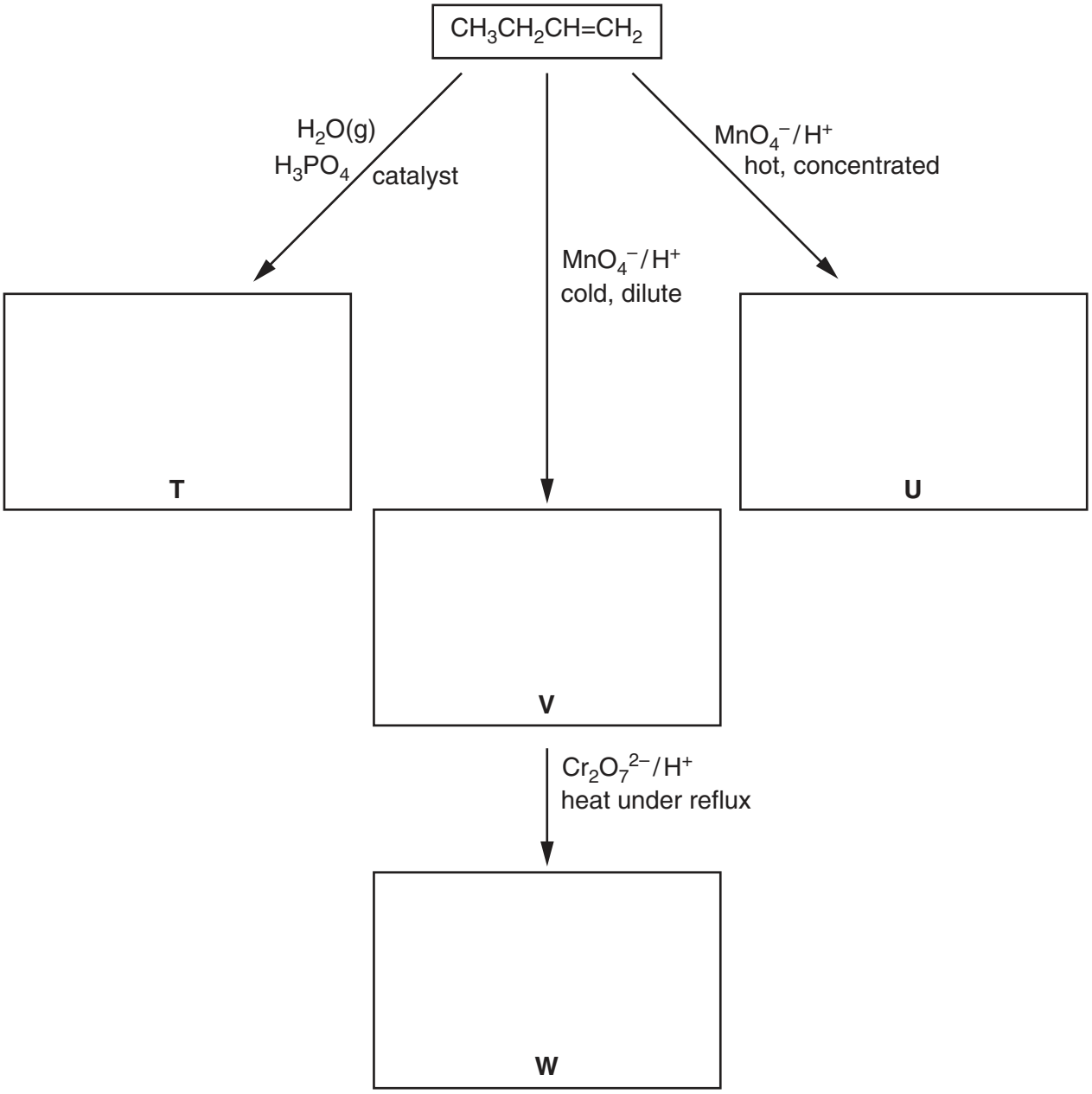

Some reactions of but-1-ene are given below.

In **each** empty box, draw the structural formula of the organic compound formed.

[5]



https://xtremepape.rs/

**(b)** Compound **T** reacts with compound **U**.

Draw the **displayed** formula of the organic product of this reaction.

*For Examiner's Use*

[2]

[Total: 7]



https://xtremepape.rs/

For Examiner's Use

**5** Astronomers using modern telescopes of various types have found many molecules in the dust clouds in space. Many of these molecules are those of organic compounds and astronomers constantly look for evidence that amino acids such as aminoethanoic acid, $H_2NCH_2CO_2H$, are present.

One molecule that has been found in the dust clouds is hydroxyethanal, $HOCH_2CHO$.

**(a)** Hydroxyethanal contains two functional groups.

**(i)** Name, **as fully as you can**, each of the functional groups present in hydroxyethanal.

**1** .....

**2** .....

**(ii)** For **each** functional group, identify a reagent that will react with this group and **not** react with the other functional group present.
In each case, describe what would be observed when this reaction is carried out.

**functional group 1** reagent .....

observation.....

**functional group 2** reagent .....

observation..... [7]

**(b)** Give the **skeletal** formulae of the organic compounds formed when hydroxyethanal is reacted separately with the following.

**(i)** $NaBH_4$

**(ii)** $Cr_2O_7^{2-}/H^+$ under reflux conditions

[2]



https://xtremepape.rs/

In a school or college laboratory, it is possible to convert a sample of hydroxyethanal into aminoethanoic acid in a three-step process.

$$HOCH_2CHO \xrightarrow{\text{step 1}} \mathbf{X} \xrightarrow{\text{step 2}} \mathbf{Y} \xrightarrow{\text{step 3}} H_2NCH_2CO_2H$$

By considering the possible reactions of the functional groups present in hydroxyethanal, you are to deduce a possible route for this conversion.

**(c)** **(i)** In the boxes below, draw the structural formulae of your suggested intermediates **X** and **Y**.

| | |
|---|---|
| **X** | **Y** |

**(ii)** State the reagents for **each** of the three steps you have chosen.

step 1.....

step 2.....

step 3..... [5]

[Total: 14]



https://xtremepape.rs/

**BLANK PAGE**

Permission to reproduce items where third-party owned material protected by copyright is included has been sought and cleared where possible. Every reasonable effort has been made by the publisher (UCLES) to trace copyright holders, but if any items requiring clearance have unwittingly been included, the publisher will be pleased to make amends at the earliest possible opportunity.

University of Cambridge International Examinations is part of the Cambridge Assessment Group. Cambridge Assessment is the brand name of University of Cambridge Local Examinations Syndicate (UCLES), which is itself a department of the University of Cambridge.

© UCLES 2011



https://xtremepape.rs/